Graph using Vertex & Roots

Graph the following equations by finding the roots, vertex, and AOS.

7)

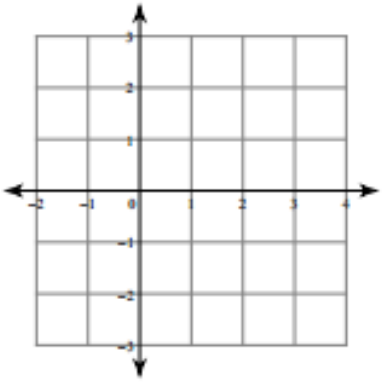

$f(x) = -x^2 + 4x - 2$

8)

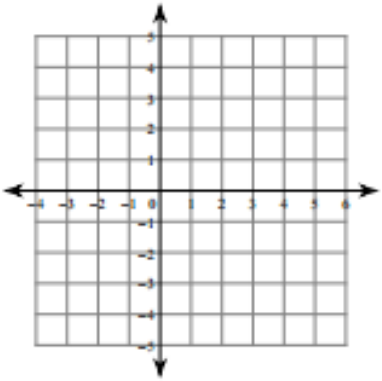

$f(x) = 2x^2 - 4x - 2$

9)

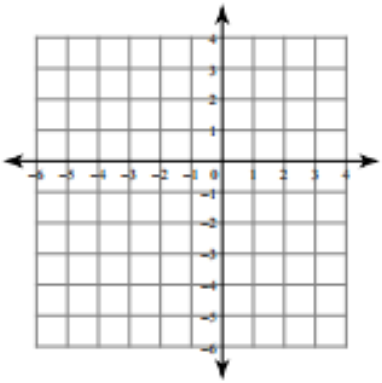

$f(x) = -2x^2 - 8x - 5$

10)

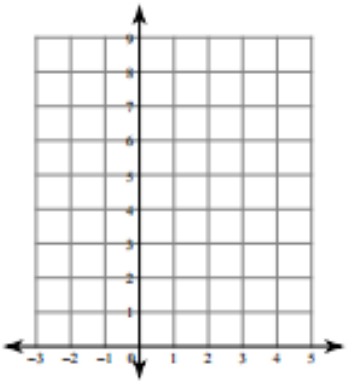

$f(x) = x^2 - 2x + 5$

11)

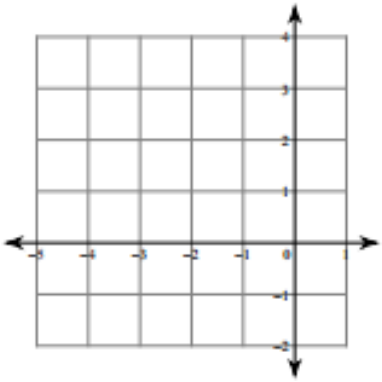

$f(x) = x^2 + 4x + 3$

12)

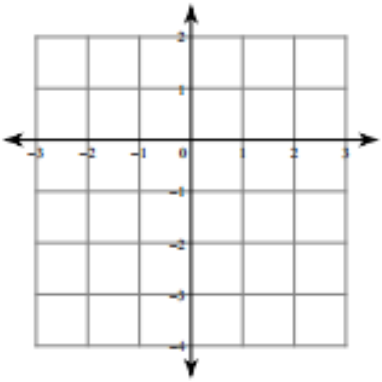

$f(x) = -x^2 - 2x$